Paper Reference 1MA1/1F
Pearson Edexcel
Level 1/Level 2 GCSE (9−1)

Mathematics

Paper 1
(Non−Calculator)
Foundation Tier

Tuesday 21 May 2019 − Morning

Diagram Book

In the boxes below, write your name, centre number and candidate number.

Surname					
Other names					
Centre Number					
Candidate Number					

Y54155A

Pearson

INSTRUCTIONS

There may be spare copies of some diagrams in case you need them.

THIS DIAGRAM BOOK MUST BE RETURNED WITH THE QUESTION PAPER AT THE END OF THE EXAMINATION.

Contents

Page	
4	Question 6
5	Question 7
6	Question 12(a)
7	Question 12(b)
8	Question 18
9	Question 20
10	Question 21
11	Question 22
12	Question 22 (Spare copy)
13	Question 23
14	Question 25
15	Question 26
16	Question 26 (Spare copy)
17	Question 27
18	Question 28
19	Question 29

Question 6

Travel	£150
Hotel	£50 for each day
Spending money	£250

Question 7

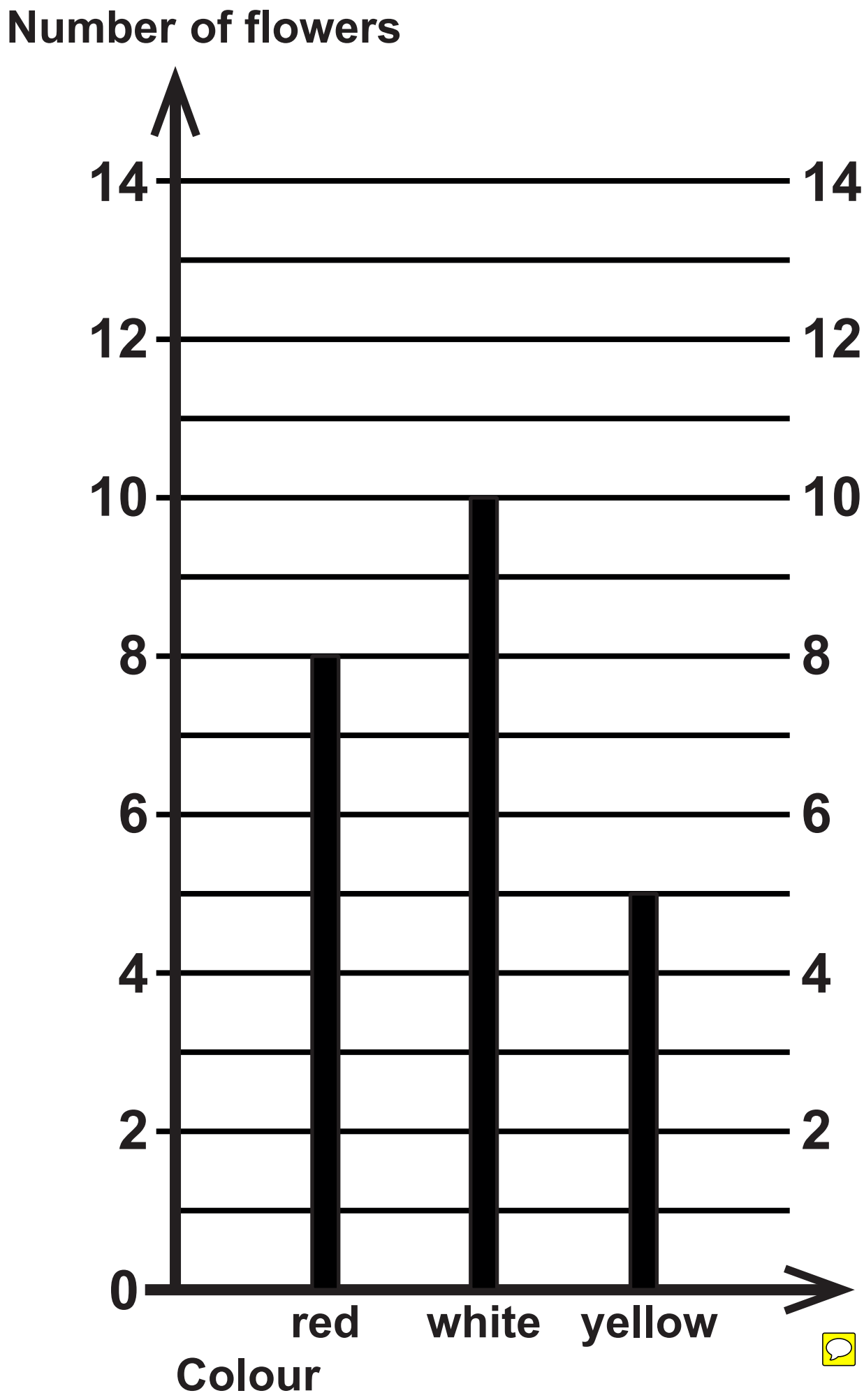

Question 12(a)

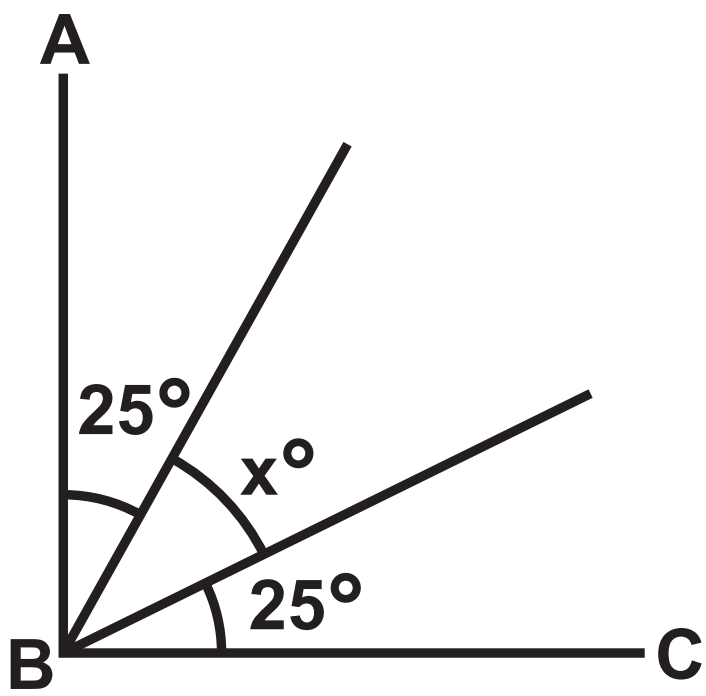

Question 12(b)

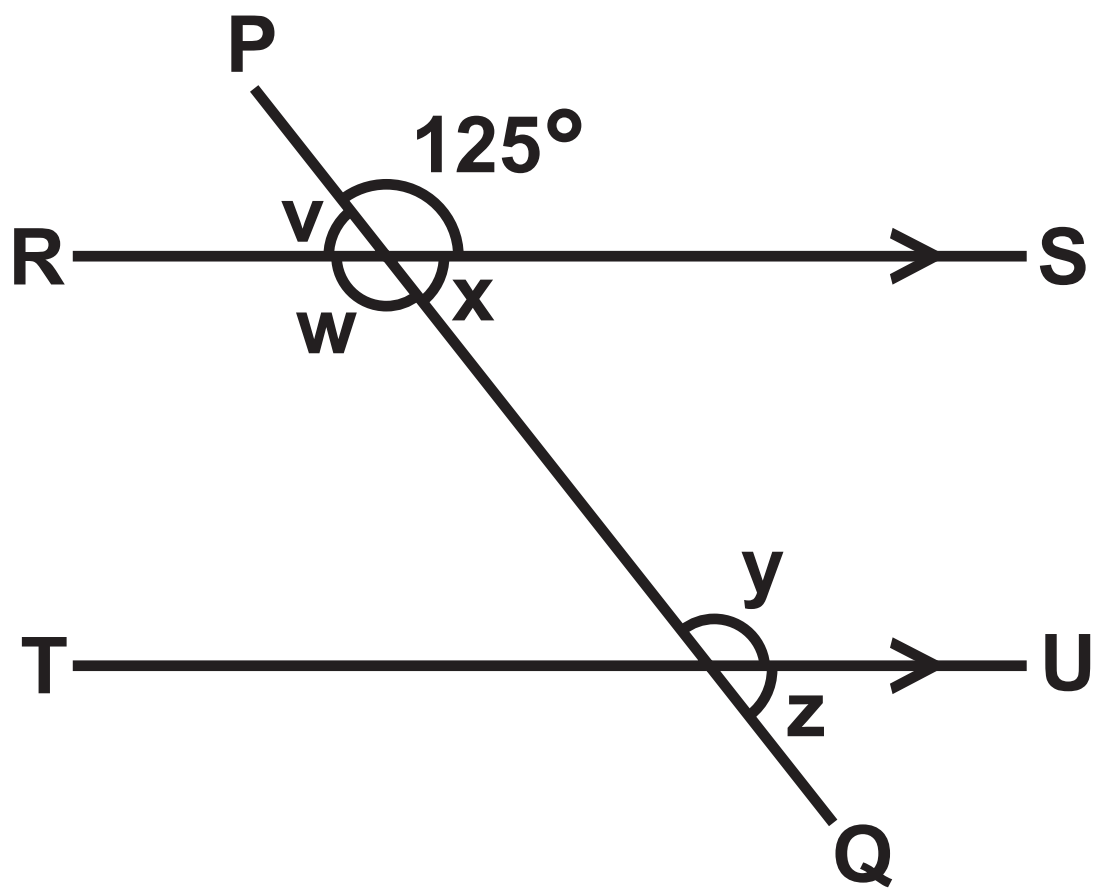

Question 18

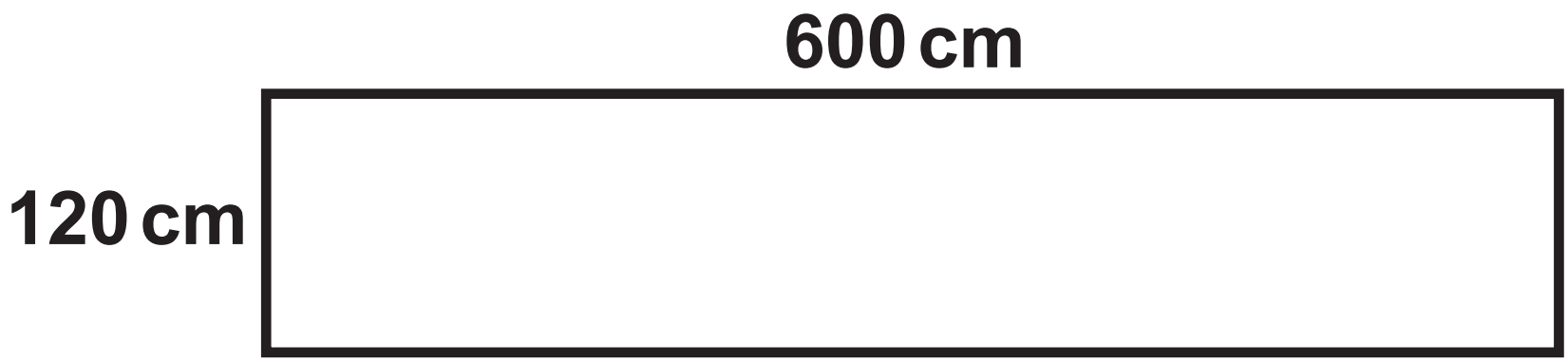

Question 20

Square **A**

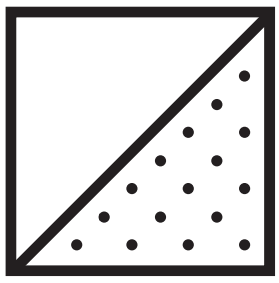

Square **B**

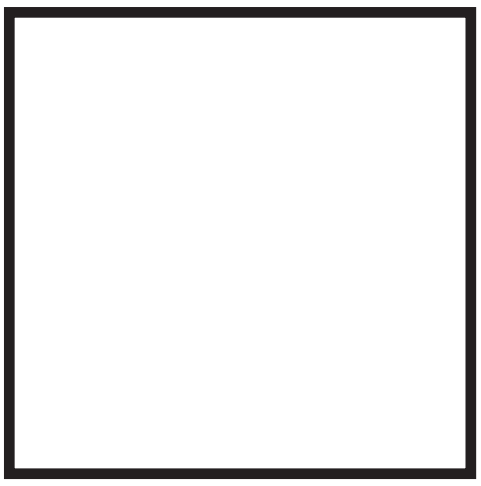

Question 21

There are 22 girls in the class.
9 of the girls walk to school.
7 of the boys cycle to school.
6 of the 10 students who get the bus to school are boys.

Question 22

Colour	Probability
blue	0·2
red	
yellow	

Question 22

Colour	Probability
blue	0·2
red	
yellow	

Question 23

Deon needs 50 grams of sugar to make 15 biscuits.

She also needs

three times as much flour as sugar

two times as much butter as sugar

Question 25

Diagram 1

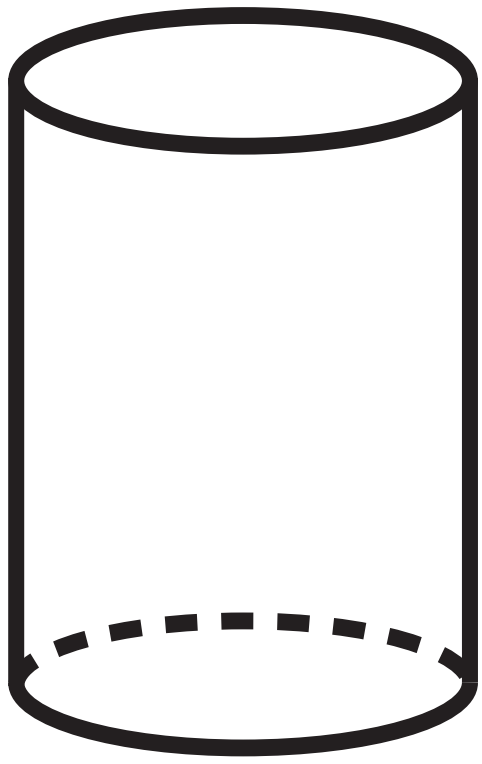

Diagram 2

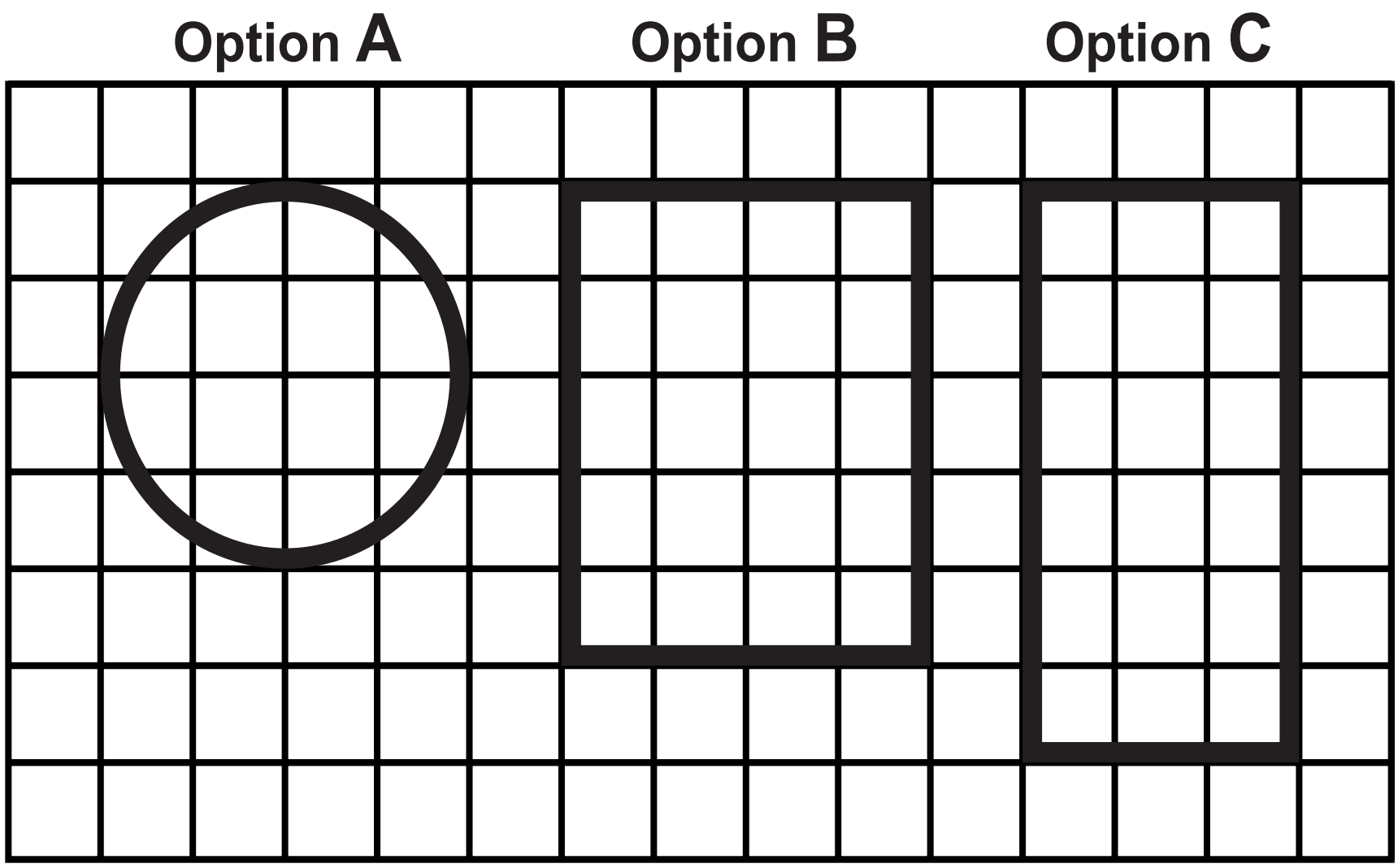

Question 26

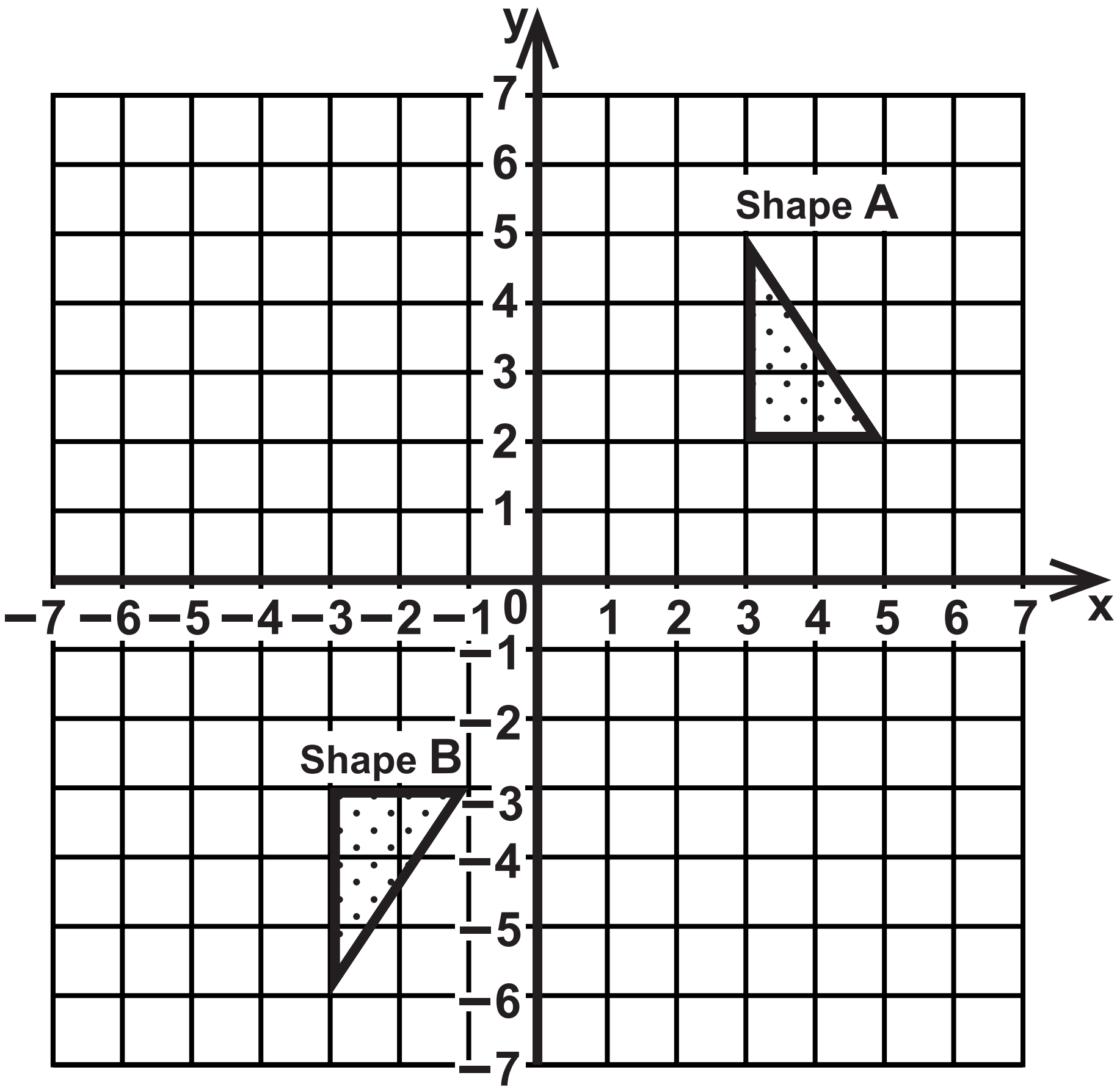

Question 26

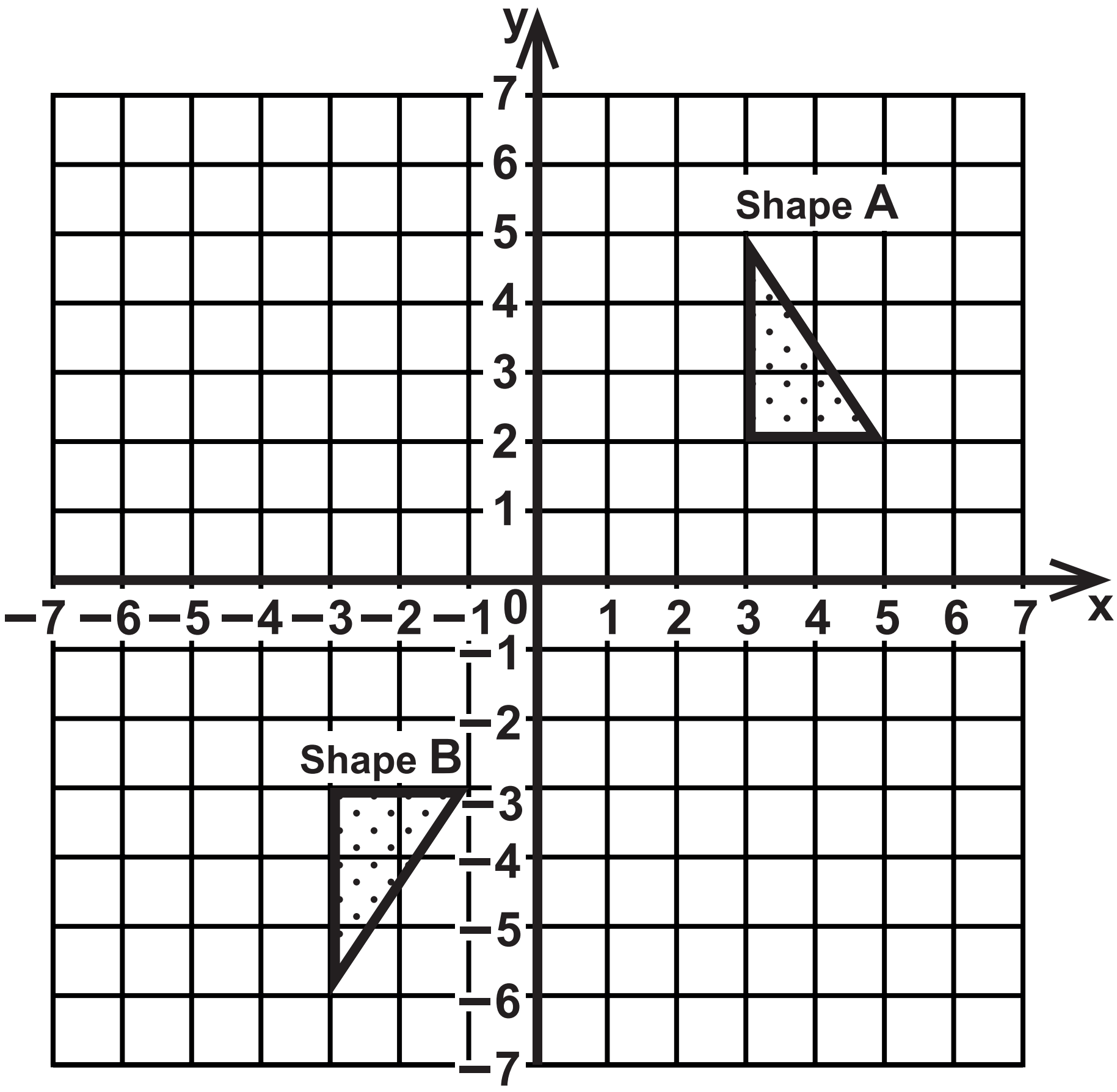

Question 27

There are

2 pens in each pack of black pens

5 pens in each pack of red pens

6 pens in each pack of green pens

On Monday,

number of packs of black pens sold : number of packs of red pens sold : number of packs of green pens sold = 7 : 3 : 4

A total of 212 pens were sold.

Question 28

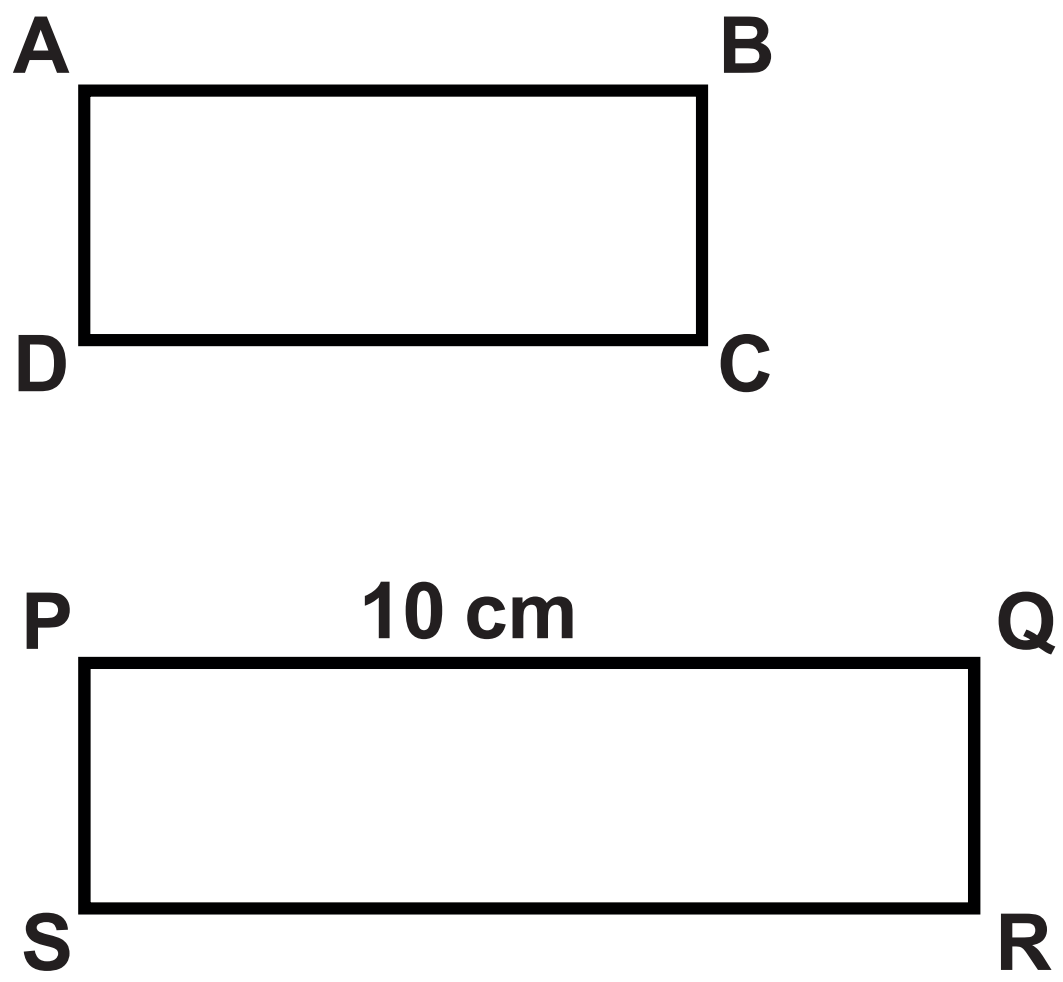

Question 29

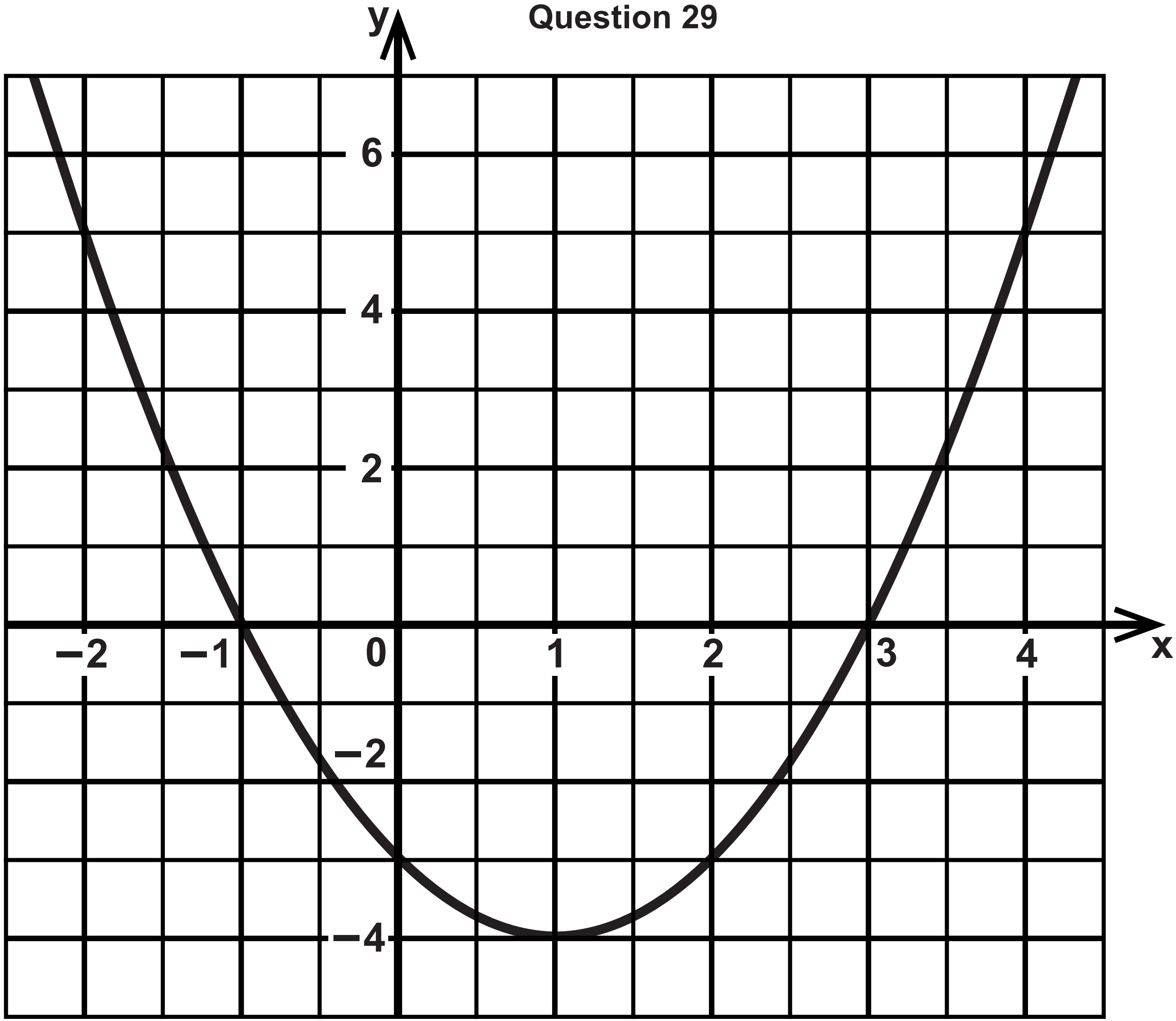